NAME _____ DATE _____

ADDITION NUMBER SENTENCES

Solve the number bond and write the number sentence with answer you got as shown in the example.

1)

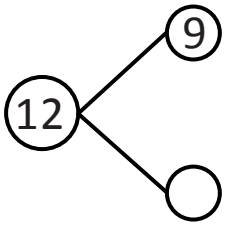

2)

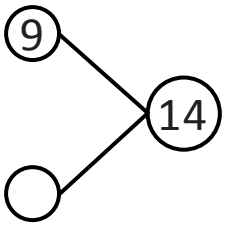

3)

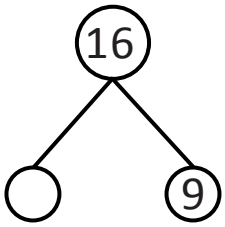

4)

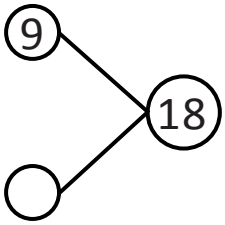

5)

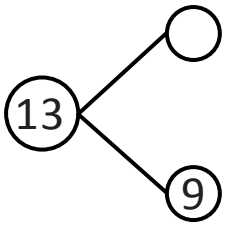

edubuzzkids.com © 2013. All Rights Reserved.